When to Add

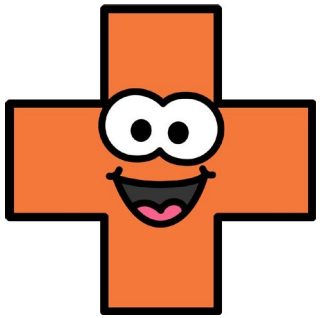

- more
- altogether
- total
- in all
- add
- join
- both

When to Subtract

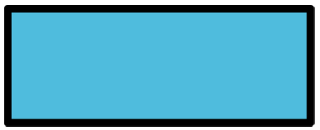

- difference
- fewer
- how many more
- how much more
- left
- less
- flew away

Start

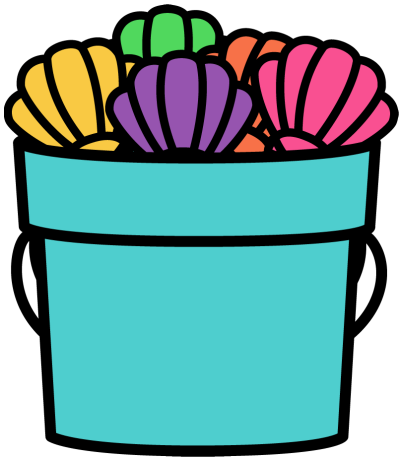

Jan found 8 shells at the beach. Her mom took away 2 of them. How many shells does she have now?

6	7	8

You Did It!

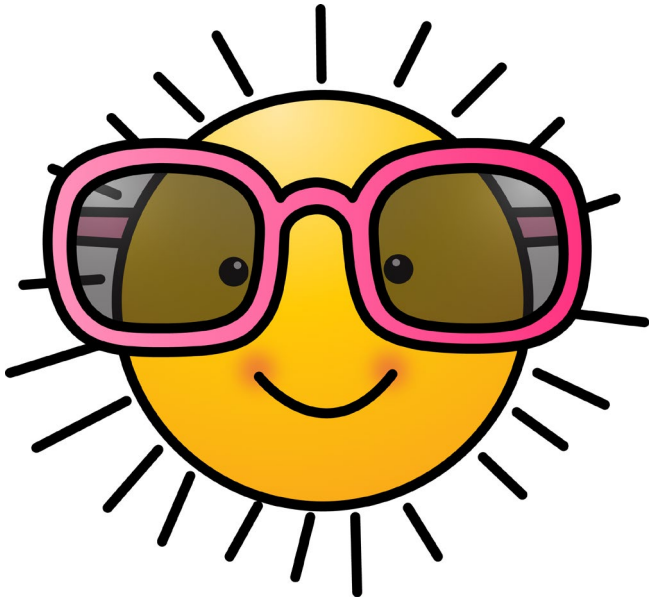

Try Again

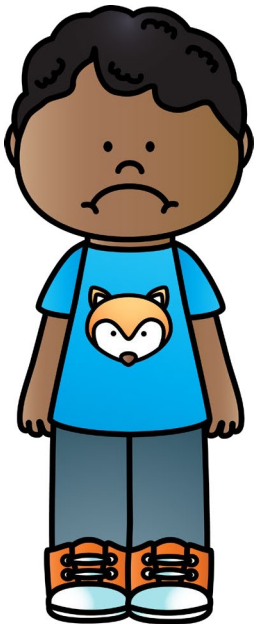

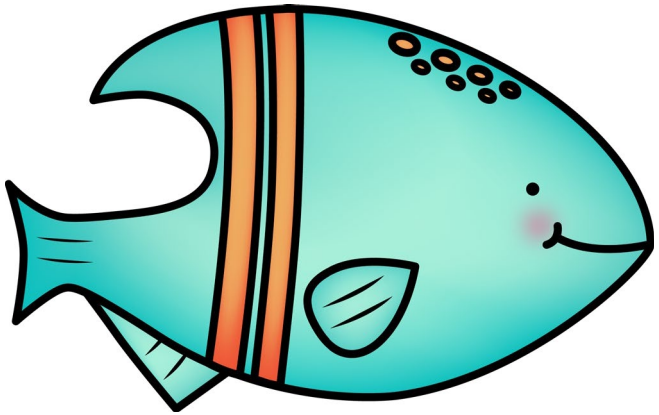

Tim caught 5 fish yesterday and 7 fish today. How many fish did he catch altogether?

11	12	13

You're Awesome!

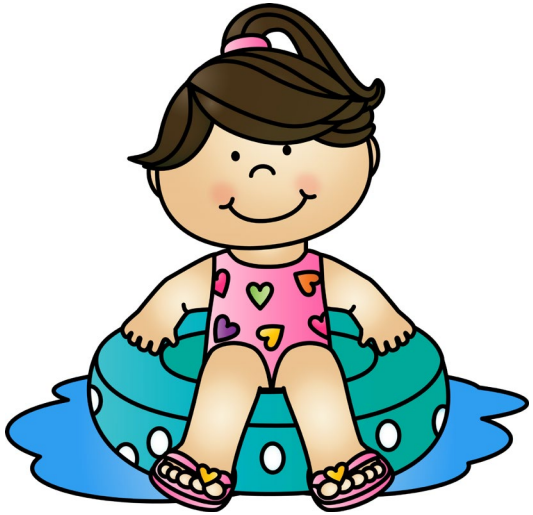

Almost...

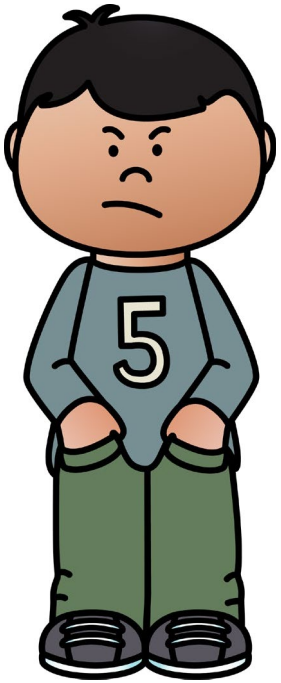

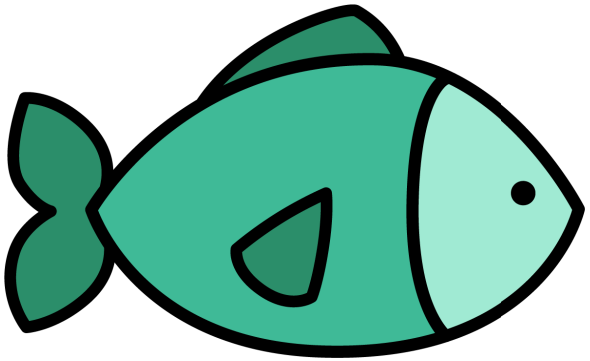

9 fish are swimming. 8 more join them. How many fish are there in all?

17	16	1

You Rock!

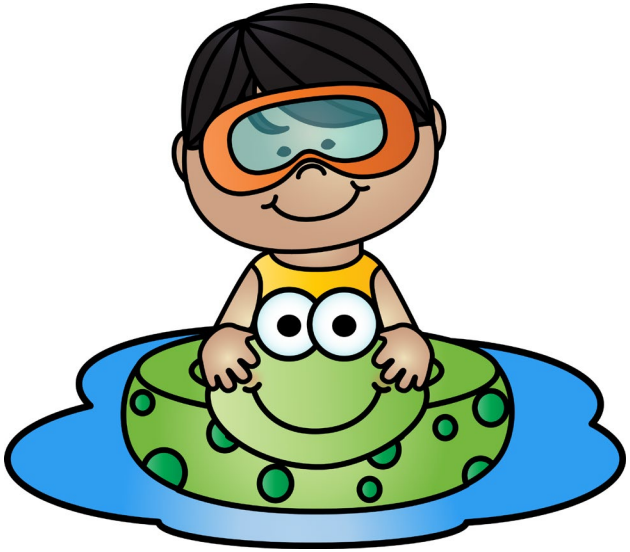

You Can Do It!

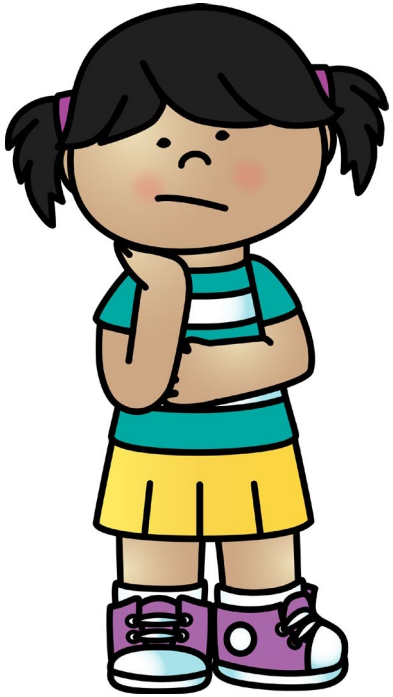

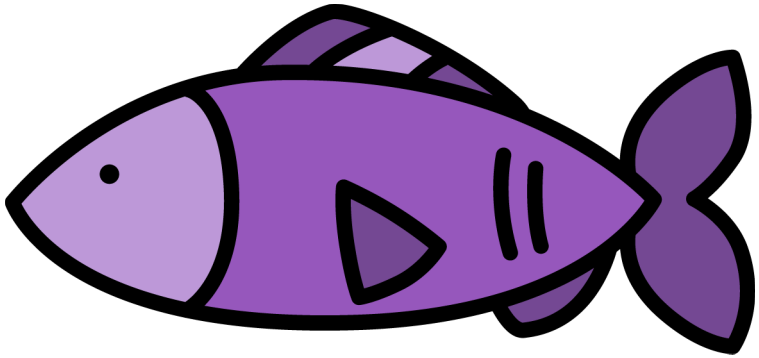

There are 5 baby fish swimming. A shark comes by and eats 2 of them. How many baby fish are left?

7	**3**	**2**

Super Job!

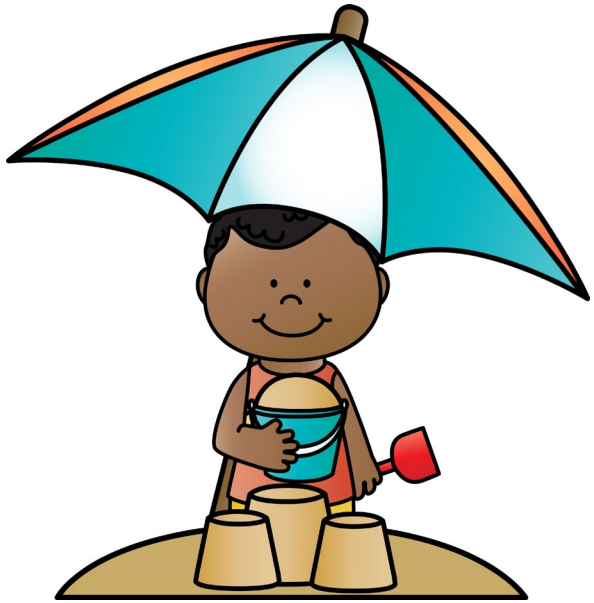

Oops!

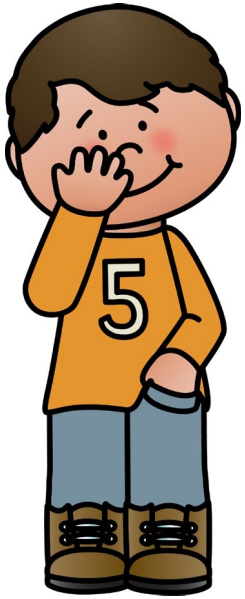

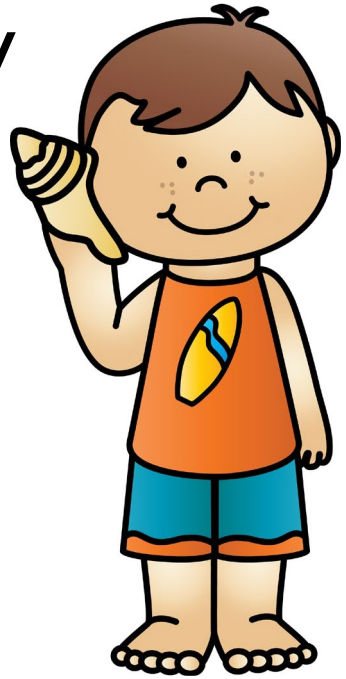

I see 4 pink seashells and 3 gray seashells. How many seashells in all?

6	8	7

You Did It!

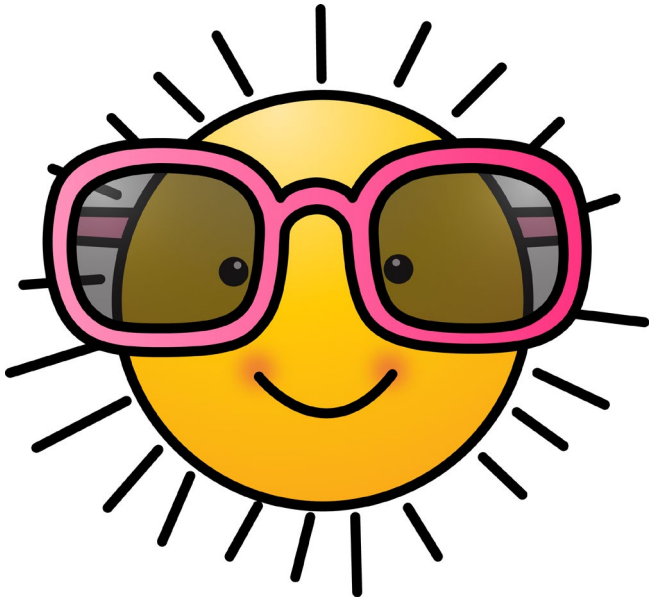

Try Again

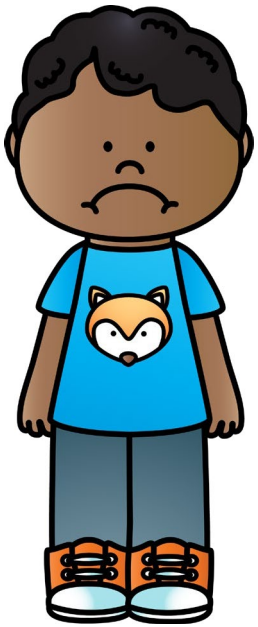

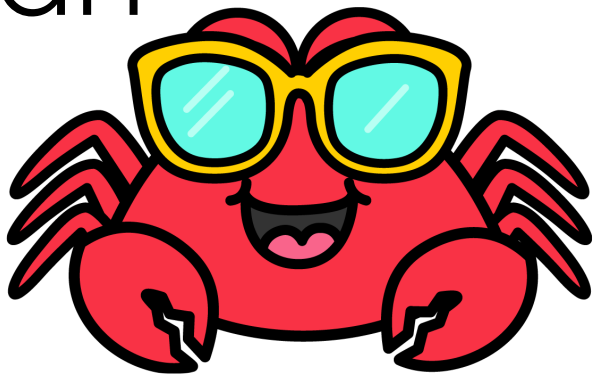

Jim sees 5 crabs on the beach and Mary sees 10 crabs on the beach. How many more crabs does Mary see than Jim?

4	15	5

You're Awesome!

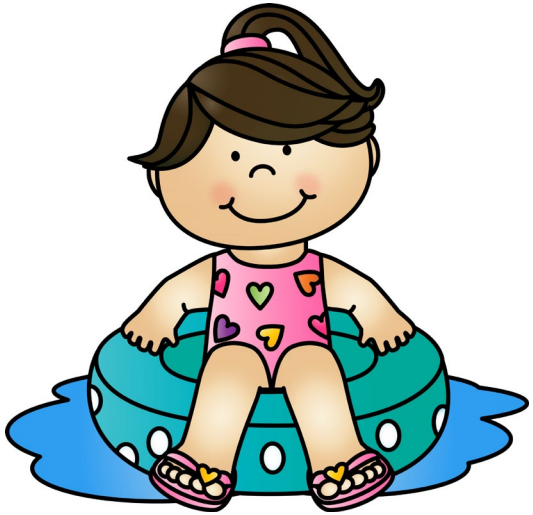

Almost...

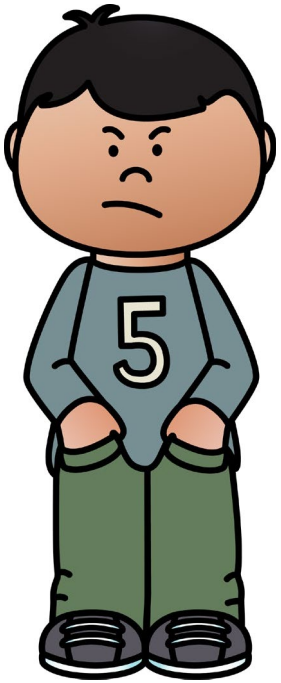

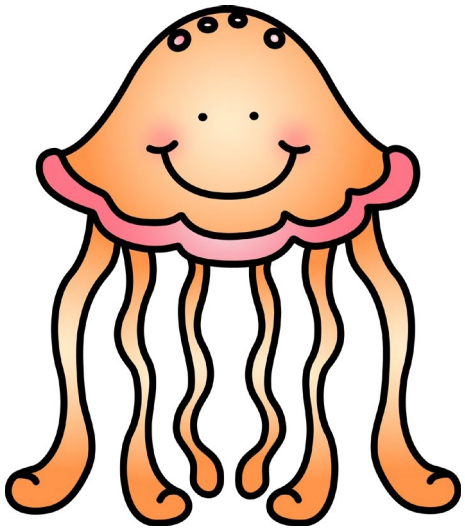

7 jellyfish are floating in the sea. 3 more join them. How many jellyfish in total?

10	4	9

You Rock!

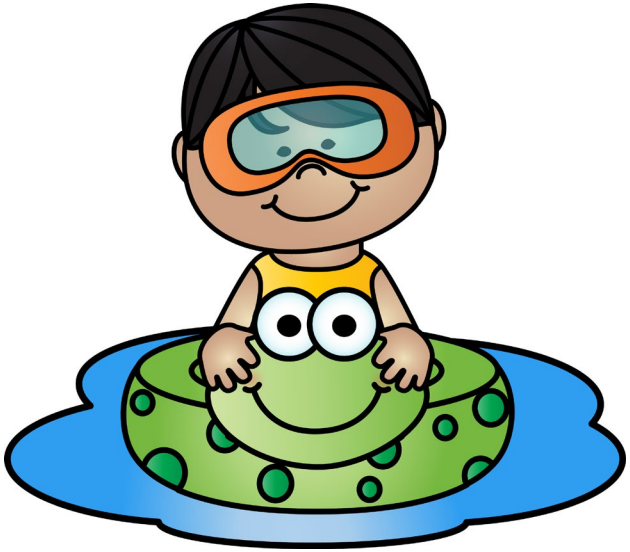

You Can Do It!

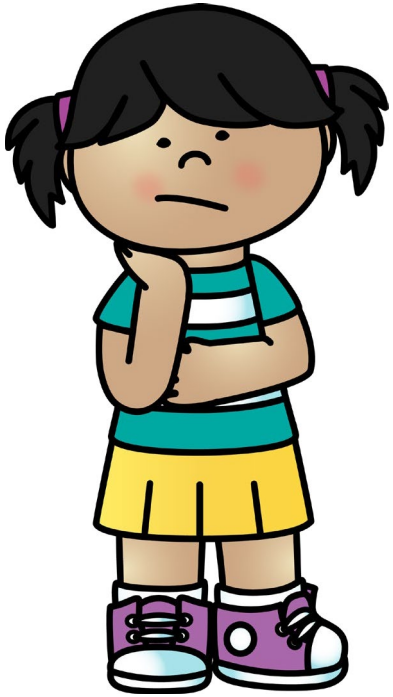

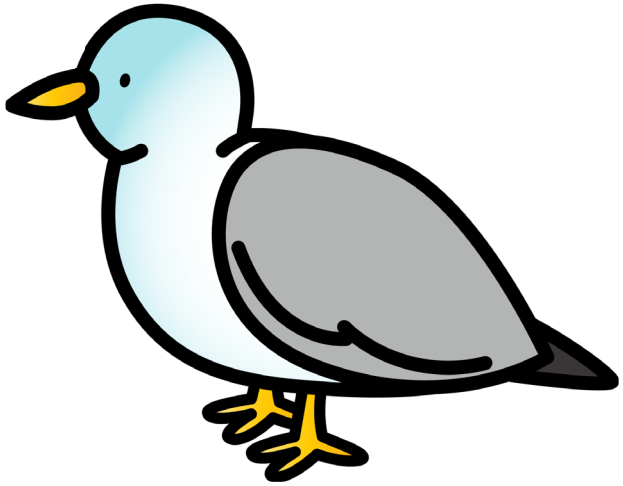

8 seagulls were sitting on the beach. 4 flew away. How many seagulls are left?

3	12	4

Super Job!

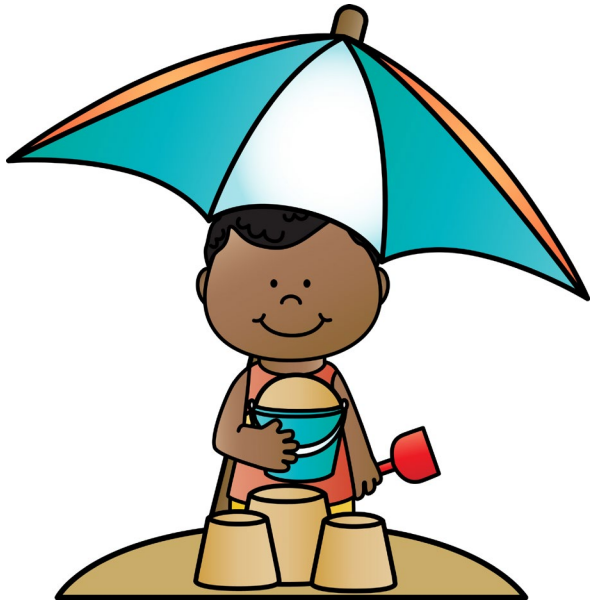

Oops!

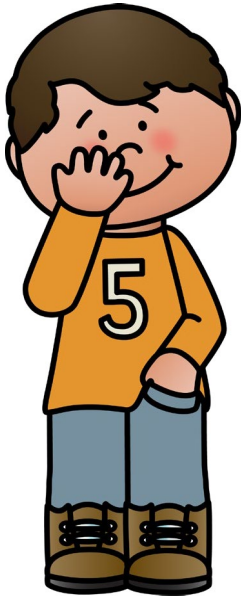

Your Finished!

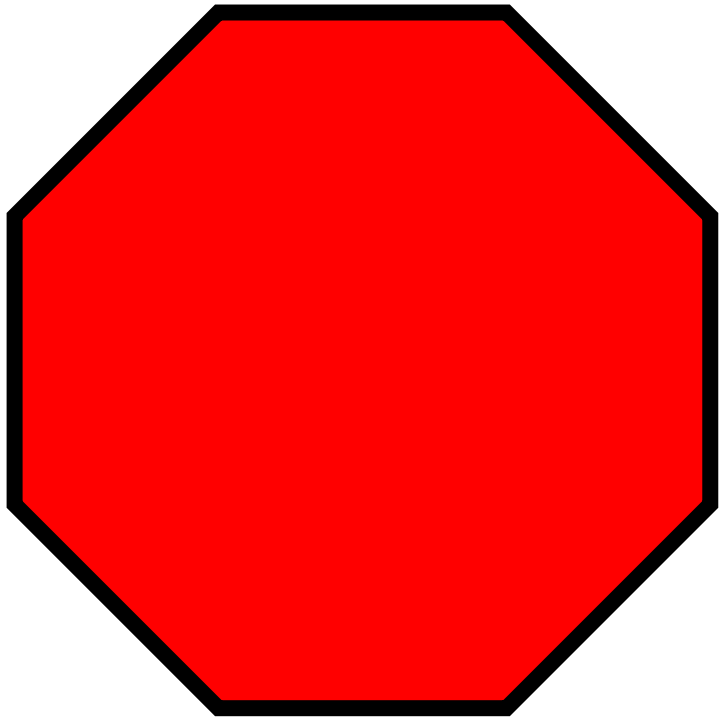

Congratulations!