Name _____

Practice
15-4

Inches, Feet, and Yards

Circle the object that is about each length.

1. a foot

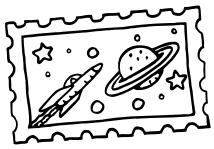
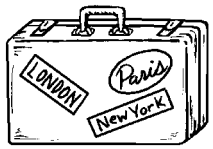

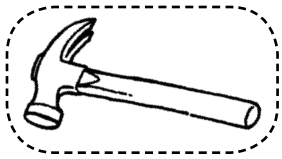

2. a yard

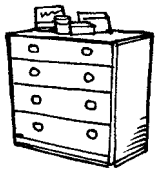
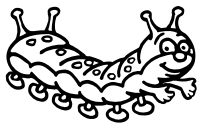
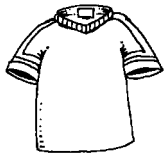

3. an inch

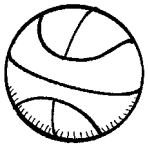
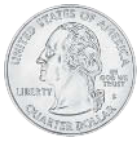
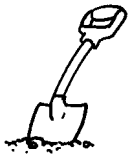

4.

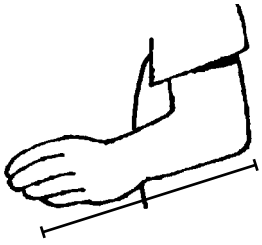

Measure from your fingertips to your elbow.

Estimate	Measure	Standard Units
about _____ paper clips	about _____ paper clips	about _____ inches

5.

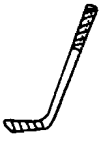

Sandy measures the length of a hockey stick. She says it is 4 units long. What unit did she use?

Ⓐ cubes

Ⓑ inches

Ⓒ feet

Ⓓ yards

6.

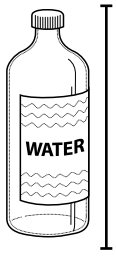

Reasonableness What is the height of the water bottle?

Ⓐ 9 cubes

Ⓑ 9 inches

Ⓒ 9 feet

Ⓓ 9 yards

Copyright © by Savvas Learning Company LLC. All Rights Reserved.